Tuesday 15th March LO: To identify the area of a shape		
I can count the squares		
I can use multiplication to work out the answer		
I can write the unit of measure after my answer		

Find the area

1.

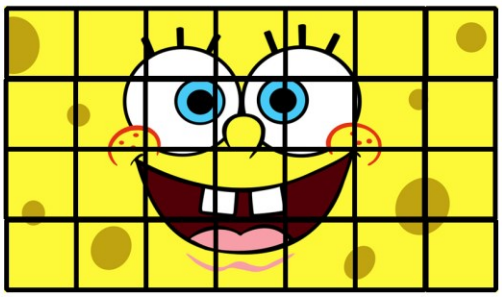

= _____

2.

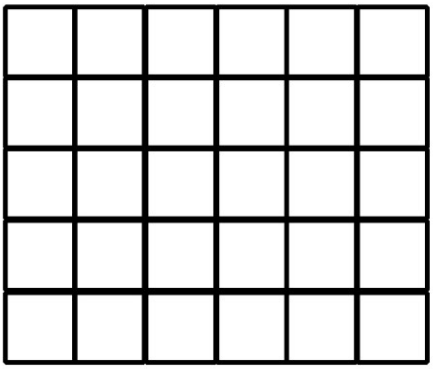

= _____

3.

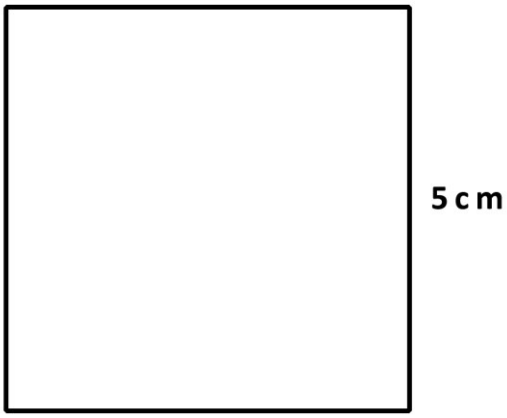

= _____

4.

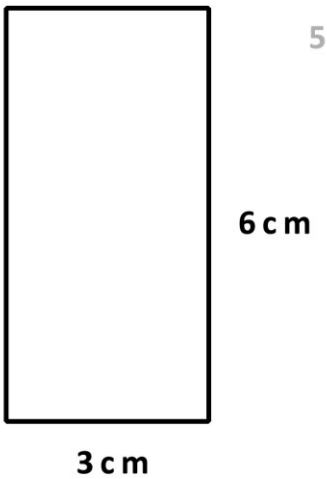

= _____

5.

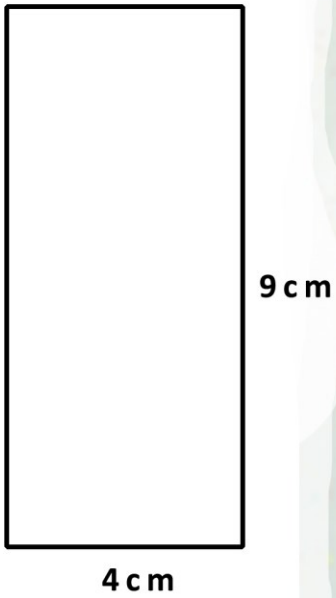

= _____

6.

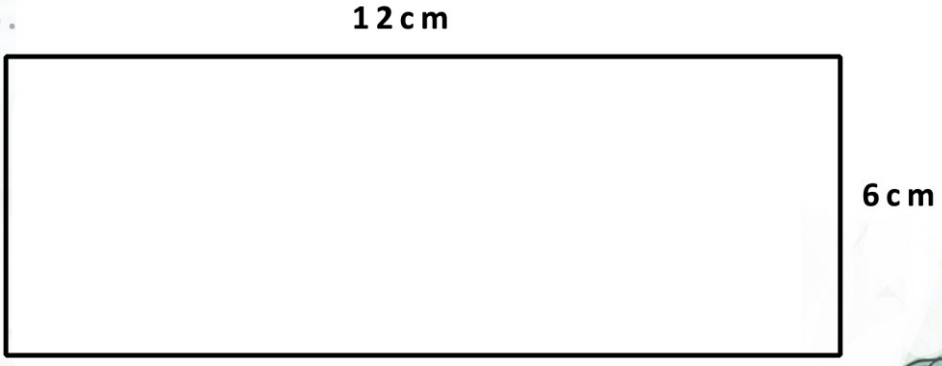

= _____

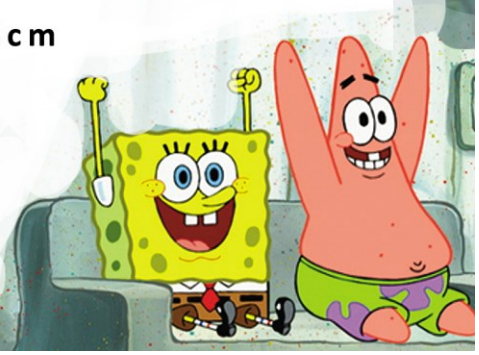